Name: _____ Date: _____

Counting Coins Worksheet

Write the value of the money in dollars.

1.

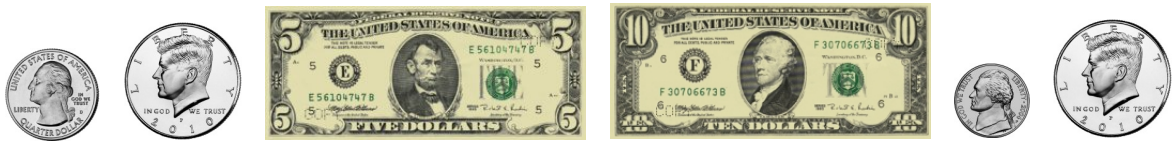

2.

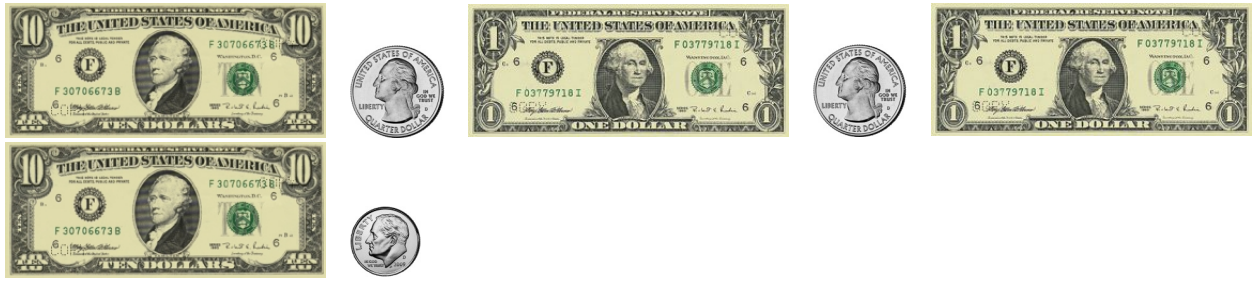

3.

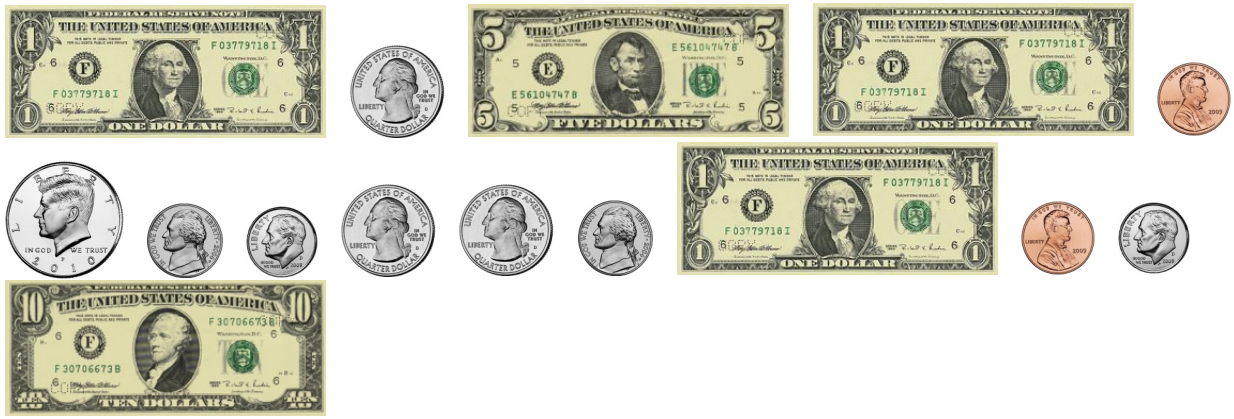

4.

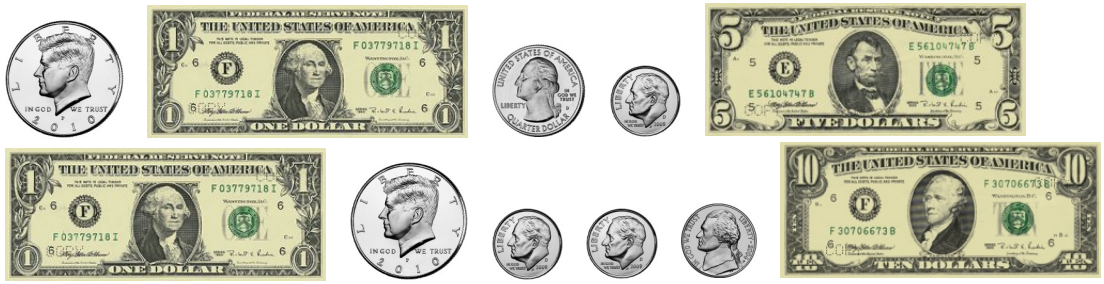

5.

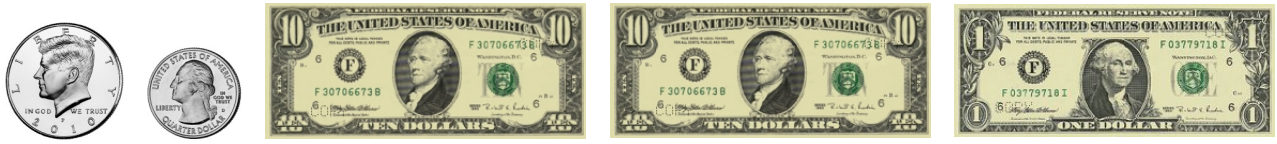

Copyright Homeschoolmath.net - **www.HomeschoolMath.net/worksheets**. *Permission to copy:* You are free to copy this worksheet to any number of students for their mathematics work. Do not distribute on websites, books, or any such material without permission.

Name: _____ Date: _____

Answer Key

1. $16.30
2. $22.60
3. $19.57
4. $18.60
5. $21.75

Copyright Homeschoolmath.net - **www.HomeschoolMath.net/worksheets**. *Permission to copy:* You are free to copy this worksheet to any number of students for their mathematics work. Do not distribute on websites, books, or any such material without permission.